Math 464 Section 2 Homework 7 Due Friday 10/18 @ 23:59

Name:_____

1. Exercise 4.5 from the text.

(a)

(b)

2. Exercise 4.6 from the text.

3. Exercise 4.8 from the text.

4. Exericse 4.26 from the text

5. Exercise 4.27 from the text